Chimie Organique

Série n°3

Exercice 1:

Dessinez la structure des isomères cis et trans pour :

1) 1,2-dichlorocyclopentane.
2) 1-bromo- 3-chlorocyclobutane.

Exercice 2:

Lesquels des composés suivants possèdent des isomères géométriques?

1) 1-pentène.
2) 3-chloropropène.
3) 1,3,5- hexatriène.

Exercice 3:

Nommer les composés suivants selon la convention E ou Z:

1) 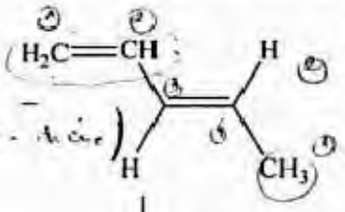

(3E) penta-1,3-diène

2) 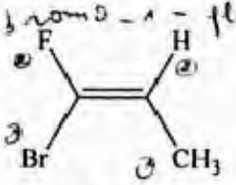

(1Z) 1-bromo-1-fluoro propène

3) 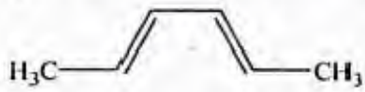

(2E,4E) hexa-2,4-diène

4) 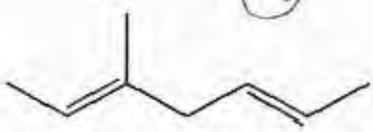

(2E,5E) 3-méthylhepta-2,5-diène

5) 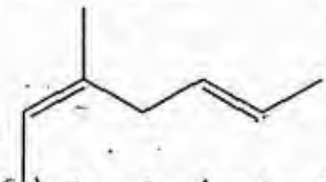

(2Z,5E)-3-méthylhepta-2,5-diène

6) 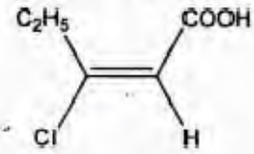

Acide (2E)-3-chloropent-2-énoïque

7) 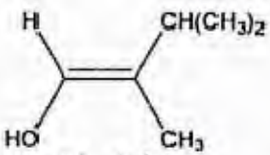

(1E)-2,3-diméthylbut-1-ène-1-ol
2,3-diméthylbut-1-ène-1-ol

8) 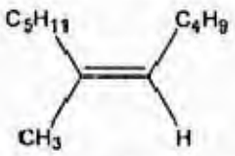

(5Z)-6-méthylnona-5-ène

9) 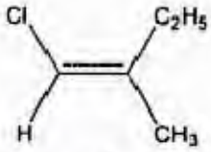

(2Z)-1-chloro-2-méthylbut-1-ène

Exercice 4:

Nommer les composés suivants:

1) 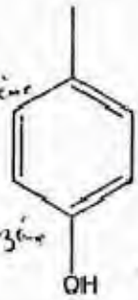

2) 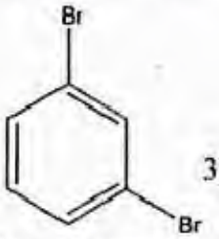

3) 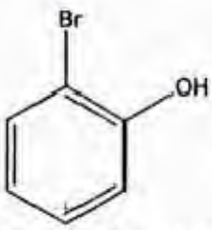

4) 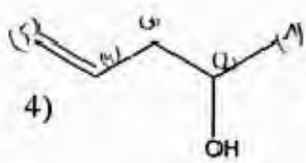

pent-4-ène-2-ol

5) 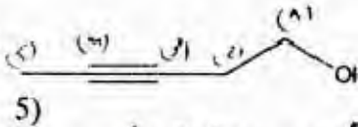

pent-3-yne-1-ol

6) 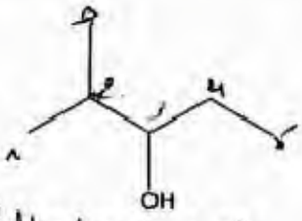

2 méthyl pent-3-ol

7) 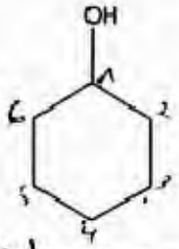

cyclohexanol

8) 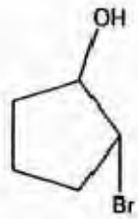

2-Bromo cyclopentanol

9) 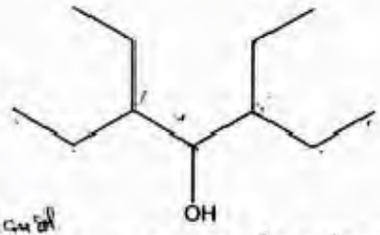

3,5-diéthylheptan-4-ol

10) 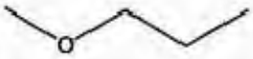

Méthoxypropane

11) 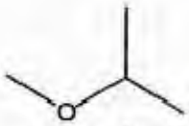

2-méthoxypropane

12) 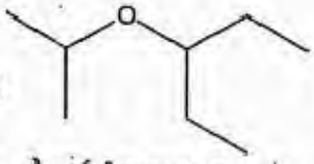

3-isopropoxypentane (isopropyl)

13) 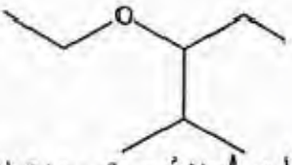

éthoxy-2-méthylpentane

14) 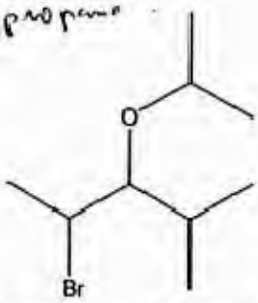

3-isopropoxy-2-bromo-4-méthylpentane

15) 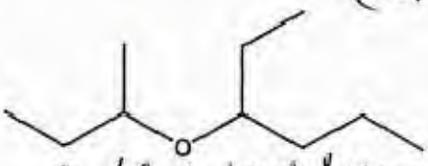

3-(2-butoxy)-hexane

16) 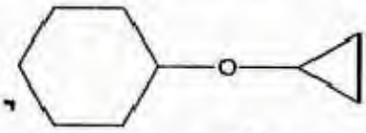

cyclopropoxycyclohexane

17) 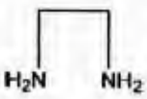

Éthane-1,2-diamine

18) 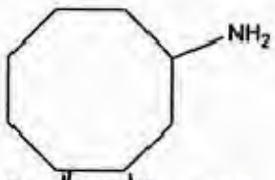

cyclo octanamine

19) 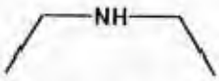

N-éthyléthanamine

20) 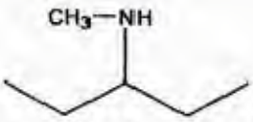

N-méthylpentan-3-amine

21) 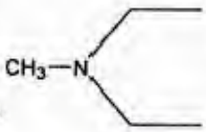

N-éthyl-N-méthyléthanamine

22) 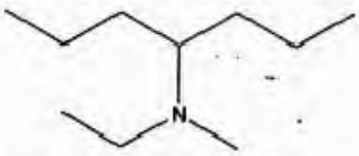

N-éthyl-N-méthylheptan-4-amine

23) 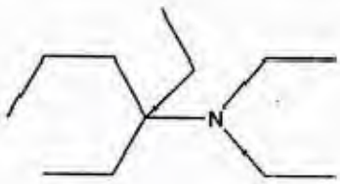

N,N,3-triméthylhexan-3-amine

Exercice 5:

Donner la formule semi-développée des composés suivants :

a) 2-méthylbutanal.
b) 3-méthylpentanal.
c) 2-méthyl-3-aminohexanal.
d) 1-méthoxy-4,5-diméthylhexan-3-one.
e) 2-hydroxy-3-méthylheptanal.
f) 6-méthylheptan-3-one.
g) Hex-5-ène-3-one.
h) Acide 3-oxobutanoïque.
i) Aldéhyde benzoïque.

ETUSUP .com

Exercice 6:

Nommer les composés suivants:

1)

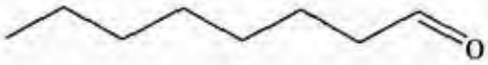

octanal

2)

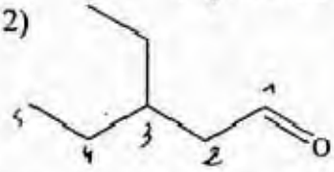

3-éthylpentanal

3)

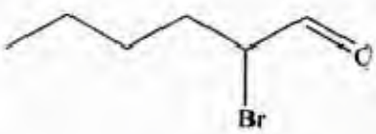

2-Bromohexanal

Pentandial

4)

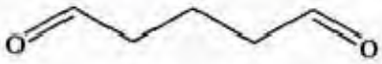

3-éthyl-4-hydroxypentanal

5)

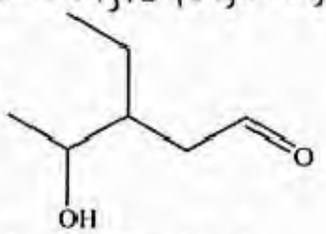

(2E,4Z)-octa-2,4-diénal

6)

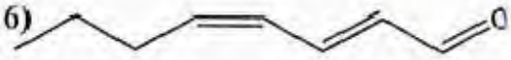

3-hydroxypropanal

7)

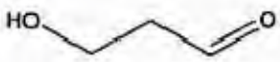

3-oxopentanal

8)

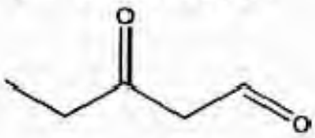

2,2-dichloro-4-propylheptan

9)

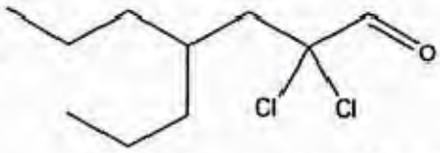

cyclohexanone

10)

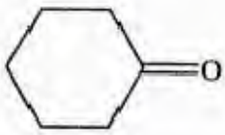

3,5-diméthylheptan-4-one

11)

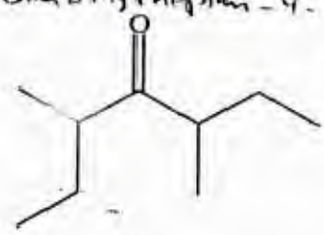

Bicyclo[2,2,1]heptanon

12)

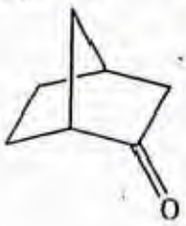

1-cyclohexylpentanone

13)

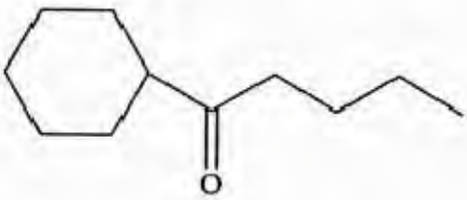

Heptane-3,5-dione

14)

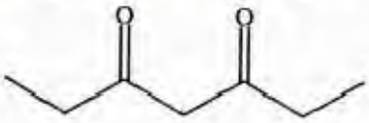

15)

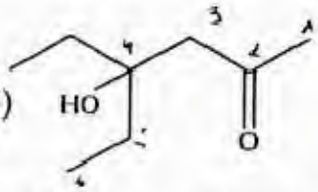

4-éthyl-4-hydroxyhexan-2-on

16)

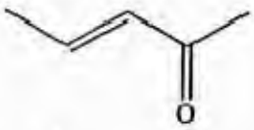

3E)pent-3-ène-2-one

17)

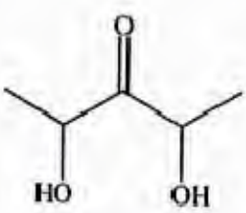

2,4-dihydroxypentan-3-one

18)

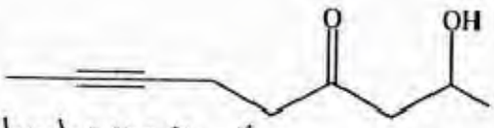

2-hydroxynon-8-yn-4-one

ETUSUP .com

Serie 3

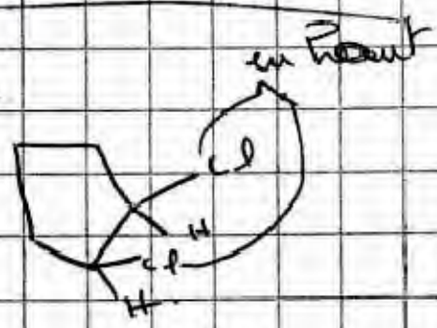

cis

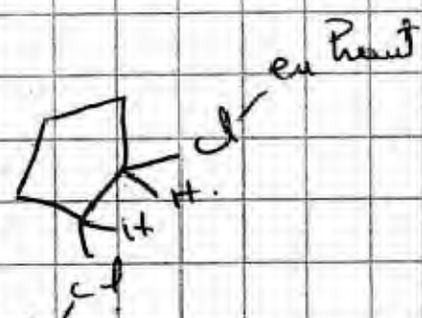

en bas

trans

a)

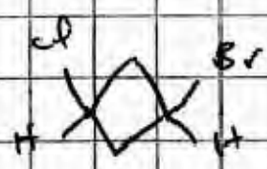

cis

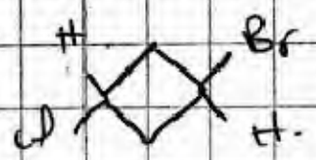

trans.

Exo 2

1) $CH_2 = CH - CH_2 - CH_2 - CH_3$.

ne possède pas

2). $CH_2 = CH - CH_2 - Cl$

ne possède pas

3) $CH_2 = CH - CH = CH - CH = CH_2$.

ETUSUP .com

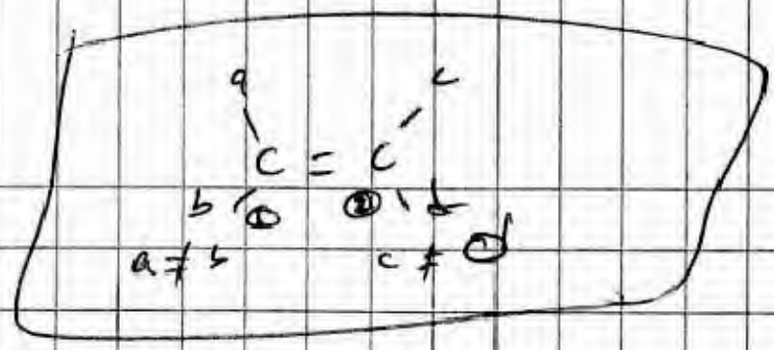

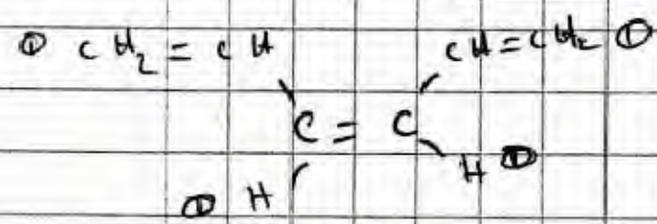

cis

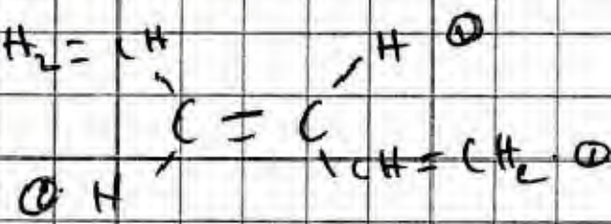

trans

Ex 3

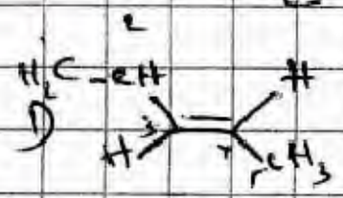

E ≡ trans ⇒ de coté opposé

Z ≡ cis ⇒ m̂ coté

(3E)-penta-1,3-diène

2) 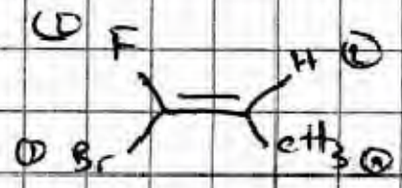

(1Z)-1-bromo-1-fluoro prop-1-ène.

3) 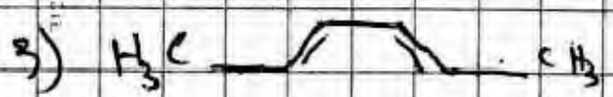

(2E,4E)-hexa-2,4-diène

4) 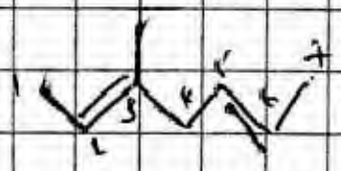

(2Z,5E)-3-méthyl hepta-2,5-diène

ETUSUP .com

5) 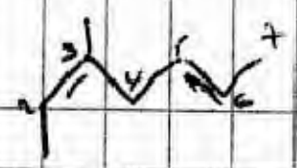

(2 E, 5 E) 3 - méthyl heptane - 2, 5 - diène.

6) 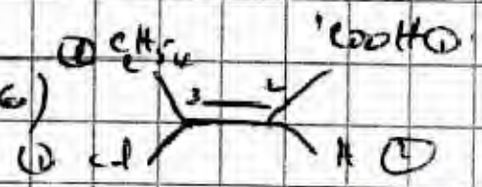

Acide (2 E) - 3 - chloro pent - 2 - enoïque.

7) 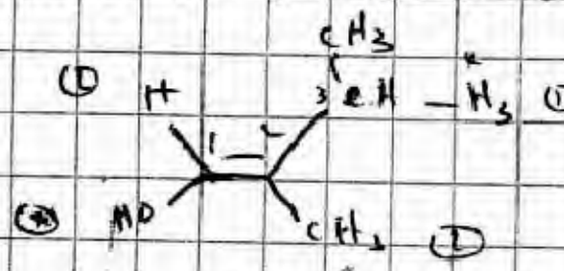

Z) (1 E) - 2, 3 - diméthyl but - 1 - ène - ol

8) 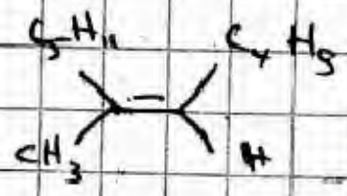

(5 Z) - 6 - méthyl undéc - 5 - ène.

9) 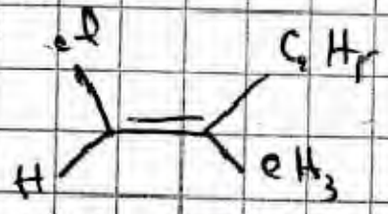

(1 Z) - 1 - chloro - 2 - méthyl but - 1 - ène.

ETUSUP .com

Exo 4

D 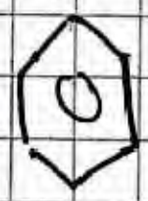

Benzène

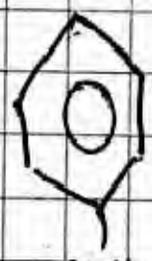

OH

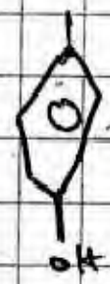

OH

p - méthylphénol
p - hydroxy toluène
p - hydroxy methyl benzène

c 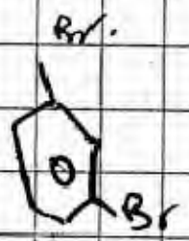

m - dibromo benzène

3) 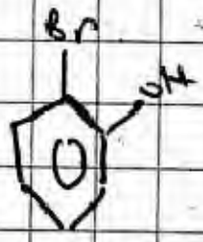

o - bromo hydroxy benzène
o - bromophénol.

4) 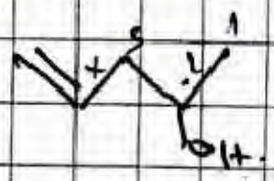

pent - 4 - èn - 2 - ol.

5) 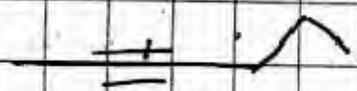

pent - 3 - yn - 1 - ol.

6) 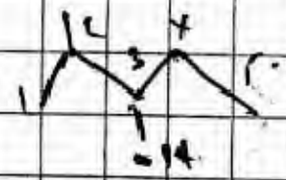

2 - methyl pentan - 3 - ol.

7) 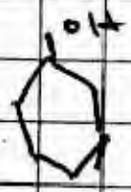

cyclo hexanol

ETUSUP .com

8) 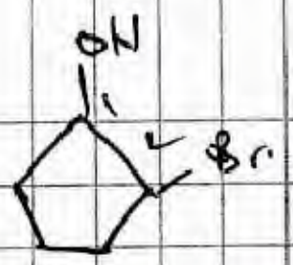

2-Bromo cyclopentan-1-ol

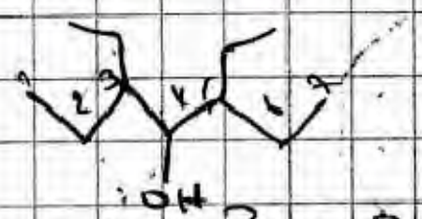

3,5-diethyl heptan-4-ol.

10) 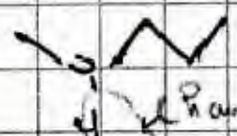

méthoxy propane.

11) 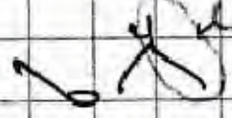

2-methoxy propane.

12) 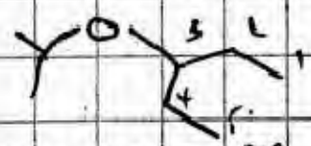

3-isopropoxypentane.

isopropyl

13) 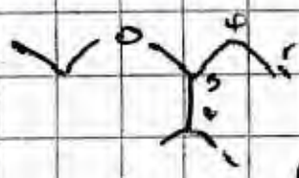

3-ethoxy-2-methyl pentane.

14) 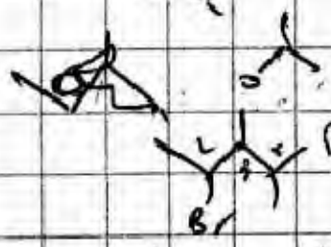

3-isopropoxy-2-bromo 4-methyl pentane.

15) 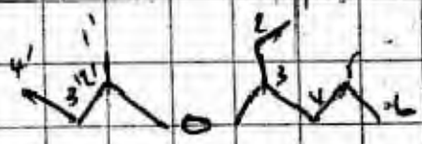

3-(2'-butoxy) hexane.

ETUSUP .com

16) 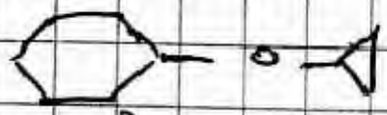

cyclopropoxy cyclo hexane.

17) 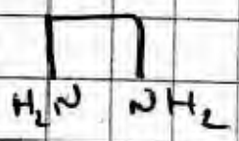

Ethane-1,2-diamine.

18) 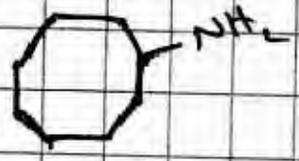

cyclooctanamine.

19) 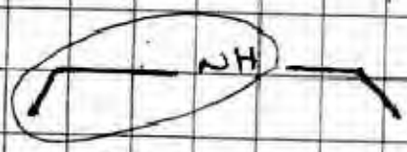

N-Ethyl Ethanamine.

20) 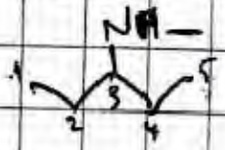

N-methyl pentane-3-amine

21) 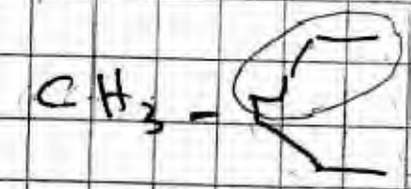

N-ethyl-N-methyl ethanamine.

22) 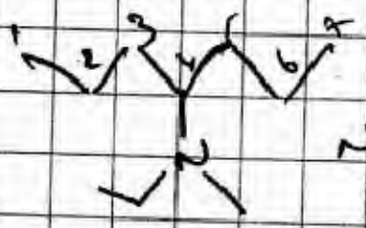

N-ethyl-N-methyl heptan-4-amine.

23) 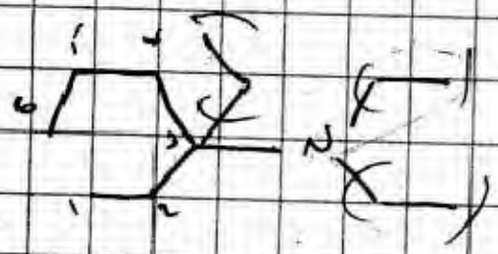

N,N,3-triEthyl hexane-3-amine.

ETUSUP .com

Exercice 1

a) $CH_3-CH_2-CH(CH_3)-C(=O)-H$

b) $CH_3-CH_2-CH(CH_3)-CH_2-C(=O)-H$

c) $CH_3-CH_2-CH_2-CH(NH_2)-CH(CH_3)-C(=O)-H$

d) $CH_3-O-CH_2-CH_2-C(=O)-CH(CH_3)-CH(CH_3)-CH_3$

e) $CH_3-CH_2-CH_2-CH_2-CH(CH_3)-CH(OH)-C(=O)-H$

f) $CH_3-CH(CH_3)-CH_2-CH_2-C(=O)-CH_2-CH_3$

g) $CH_3-CH_2-C(=O)-CH_2-CH=CH_2$

h) $CH_3-C(=O)-CH_2-C(=O)-OH$

ETUSUP .com

i) 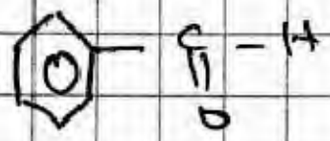

Exo 6

1) 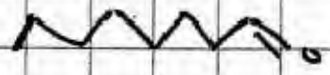 $\equiv CH_3-(CH_2)_6-\underset{\underset{O}{\|}}{C}-H$.

octanal.

2) ~~3-e Thyl~~ 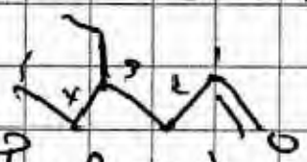

3-eThyl pentanal.

3) 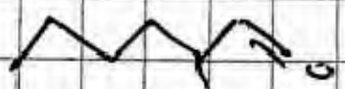

Br. 2-Bromo hexanal.

4) 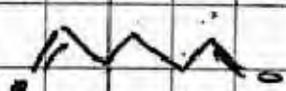

pentanedial.

c'est pas la peine de numéroter

5) 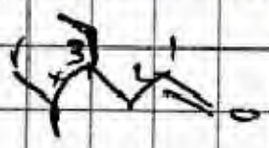

3-eThyl-4-hydroxypentanal.

6) 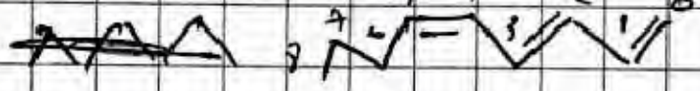

octa-2,4-diénal.

ETUSUP .com

Ex 06

7) 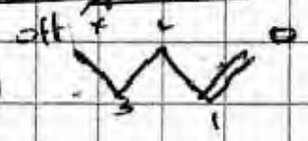

3-hydroxypropanal

8) 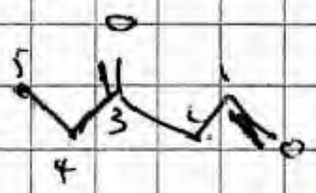

3-oxo-pentanal

9) 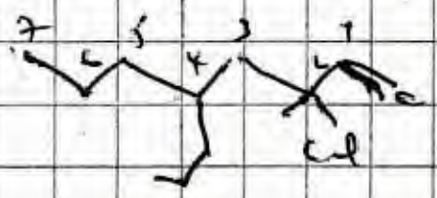

2-2-dichloro-4-propyl heptanal

10) 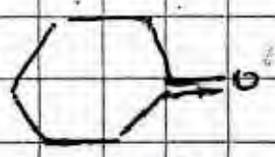

Cyclohexane

11) 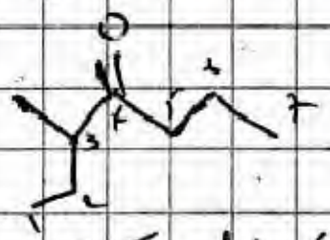

3,7-diméthyl heptan-4-one

12) 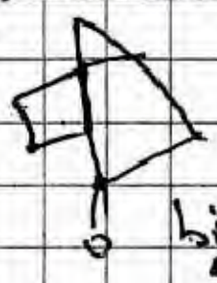

bicyclo[2,2,1] heptanone

ETUSUP .com

13) 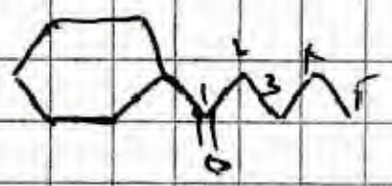

1 - cyclohexyl pentanone

14) 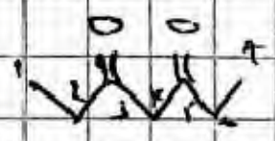

Heptan-3,5-dione

15) 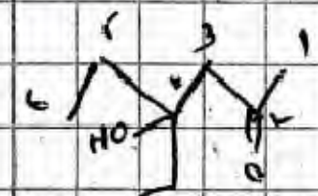

4-éthyl-4-hydroxy hexan-2-one.

16) 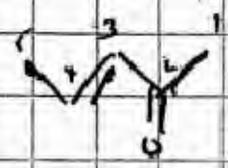

(3E)-pent-3-en-2-one.

17) 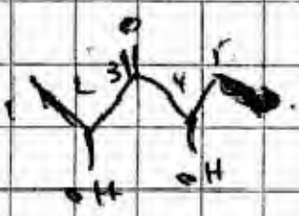

2,4-dihydroxypentan-3-one.

18) 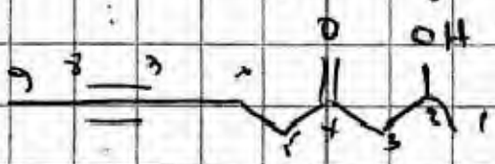

2-hydroxy non-7-yn-4-one.

ETUSUP.com

Programmation
Cours
Informatique
Optique
Chimie
Algébre
Corrigés
Mathématiques
Travaux Pratiques
Electricité
Physique
Résumés
Analyse
Diapo
Livres
Exercices
Contrôles Continus
Langues
MTU
Mécanique
Thermodynamique
Multimedia
Divers
Economie
Travaux Dirigés
Droit
Chimie Organique

et encore plus..